Place Value Assessment Pre-test/Post-test

Name: _____

Directions: Count the groups then write the number.

1.

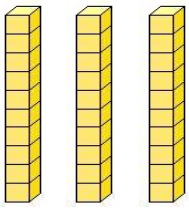

___ tens ___ ones = _____

2.

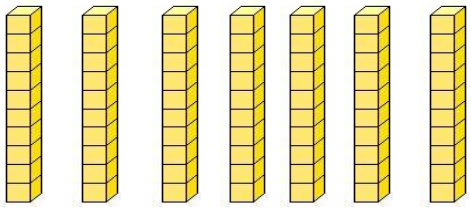

___ tens ___ ones = _____

3.

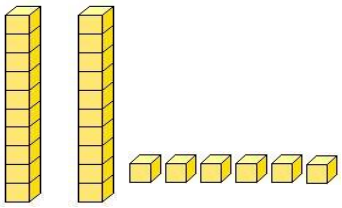

___ tens ___ ones = _____

4.

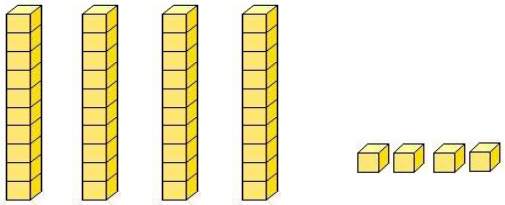

___ tens ___ ones = _____

Write the numbers.

5. 63 = _____ tens and _____ ones

6. 87 = _____ tens and _____ ones

7. 25 = _____ tens and _____ ones

8. 49 = _____ tens and _____ ones

Write the number in different ways.

9.

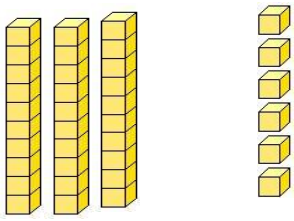

_____ tens _____ ones

_____

Write the number in different ways.

10.

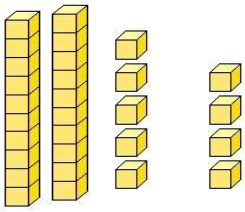

_____ tens _____ ones

_____

Write the number in different ways.

11.

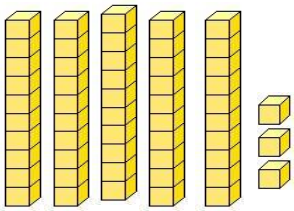

_____ tens _____ ones

_____

12.

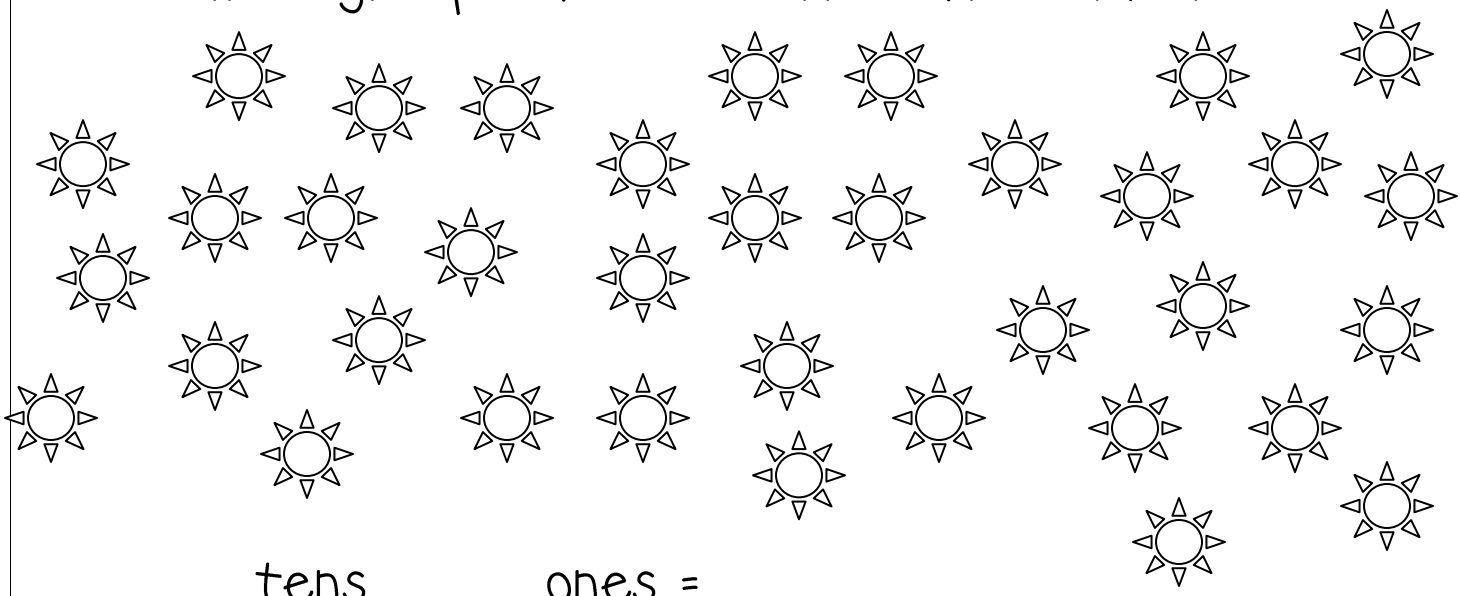

Circle groups of ten. Write the number.

_____ tens _____ ones = _____

13.

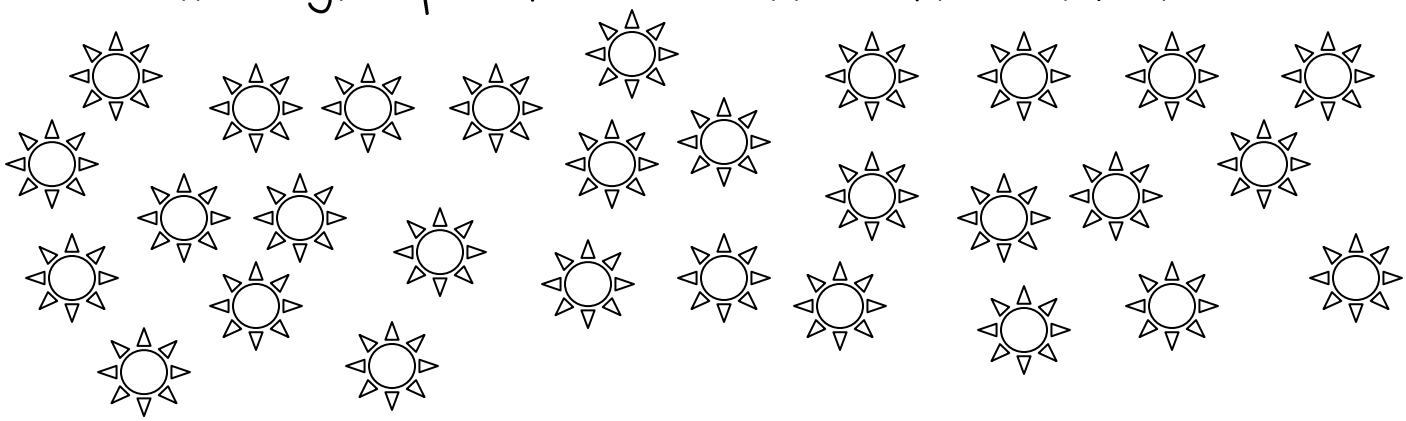

Circle groups of ten. Write the number.

_____ tens _____ ones = _____